Possible Solution

Tens	Ones
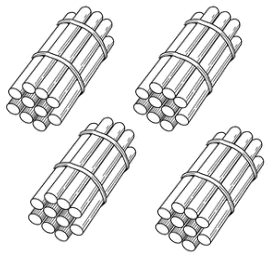	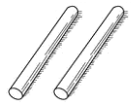
4 tens	2 ones

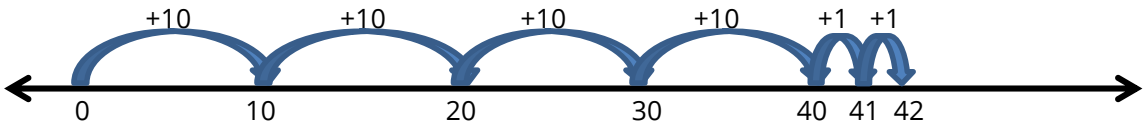

Expanded Form

40 + 2

Standard Form

42